Graphs Overview (17/6/21)

Q1 [Practice/M]

Use Kuratowski's theorem to decide whether the following graphs are planar.

(i)

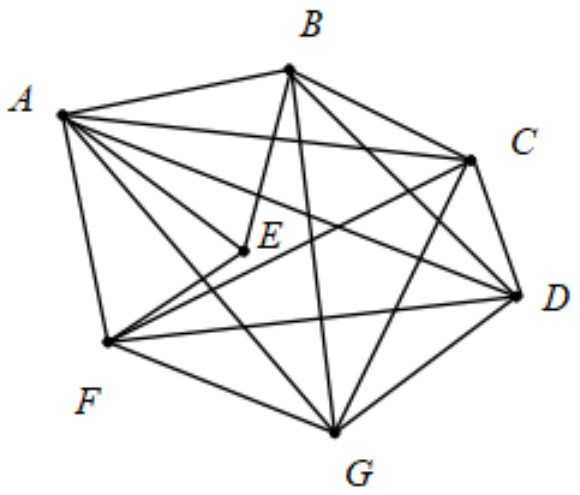

(ii)

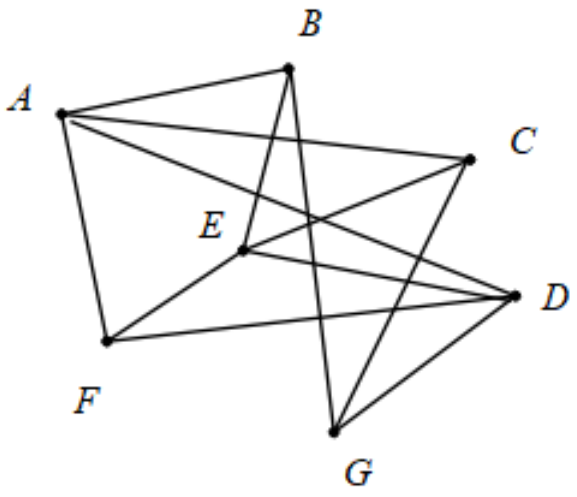

(iii)

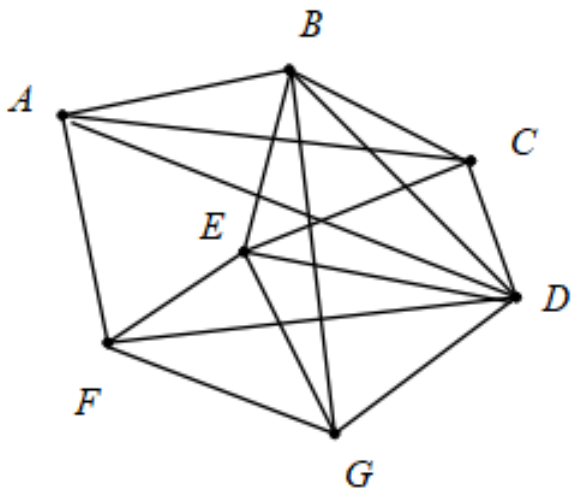

(iv)

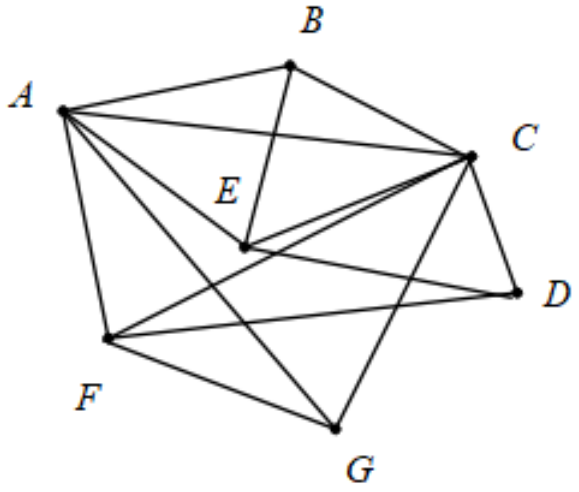

(v)

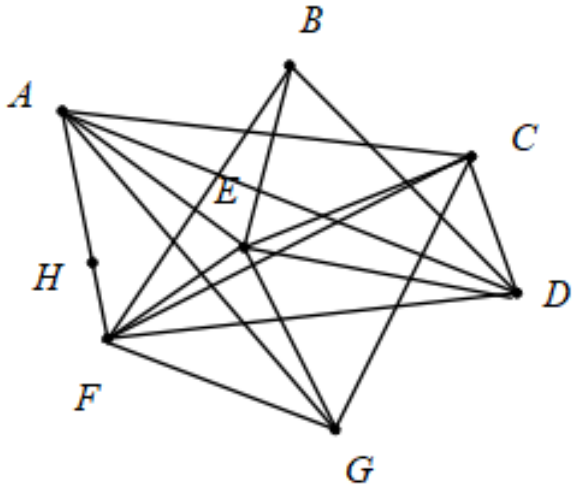

Q2 [Practice/M]

Prove that the number of arcs in K_n is $\frac{1}{2}(n-1)n$?