Critical Path Analysis – Q2 (14/12/23)

Construct an activity network for the following part of a precedence table:

	depends on
A	–
B	–
C	–
D	A, B
E	A, C

Solution

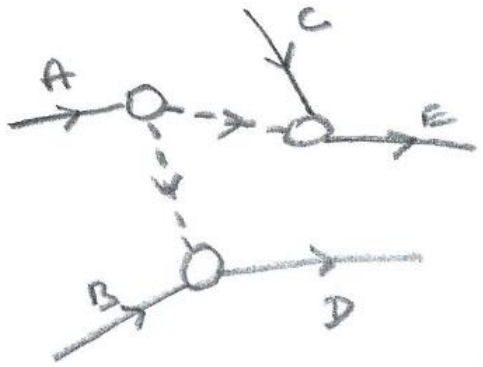

Fig. 1

Note: Fig. 2 (below) doesn't work, because it implies that E depends on B. Also, Fig. 3 doesn't work, because it implies that D depends on C.

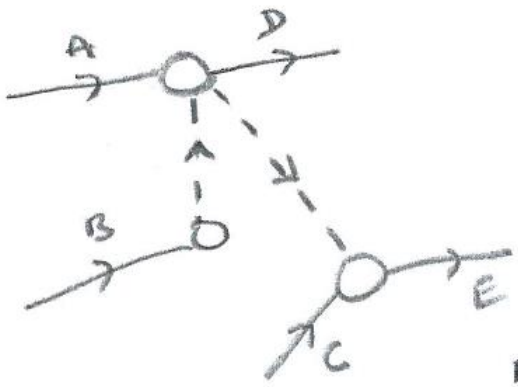

Fig. 2

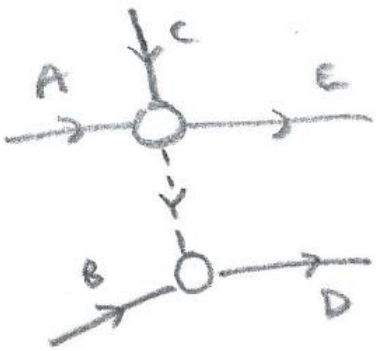

Fig. 3